Question Bank
Ist Terminal

(2016)

Subject - Maths
Class - Ist

Q.1 Write counting from 1 to 20.

Q.2. Write Number Names from One to Ten.

Q.3. Count and Write —

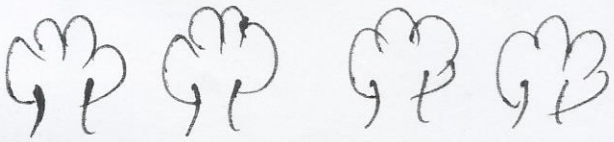

- ☐

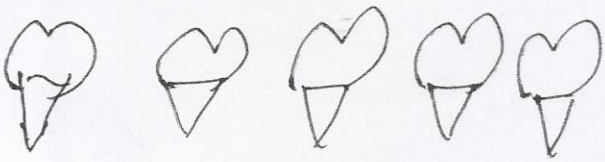

- ☐

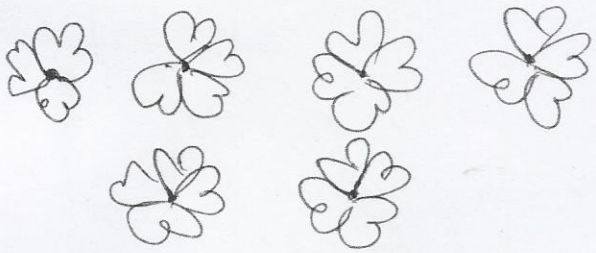

- ☐

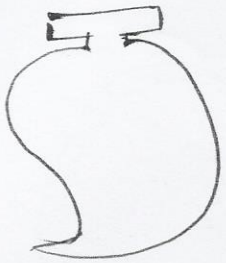

- ☐

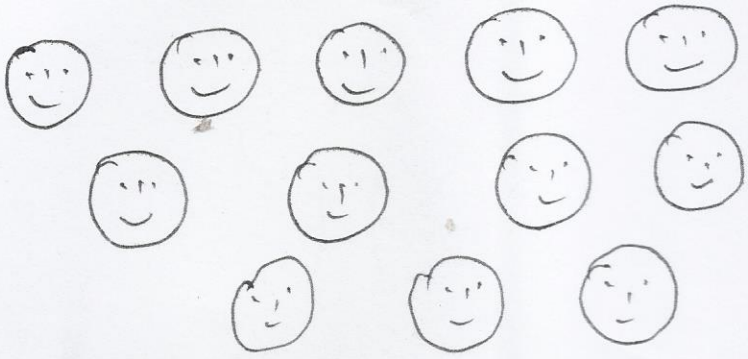

- ☐

Q.4

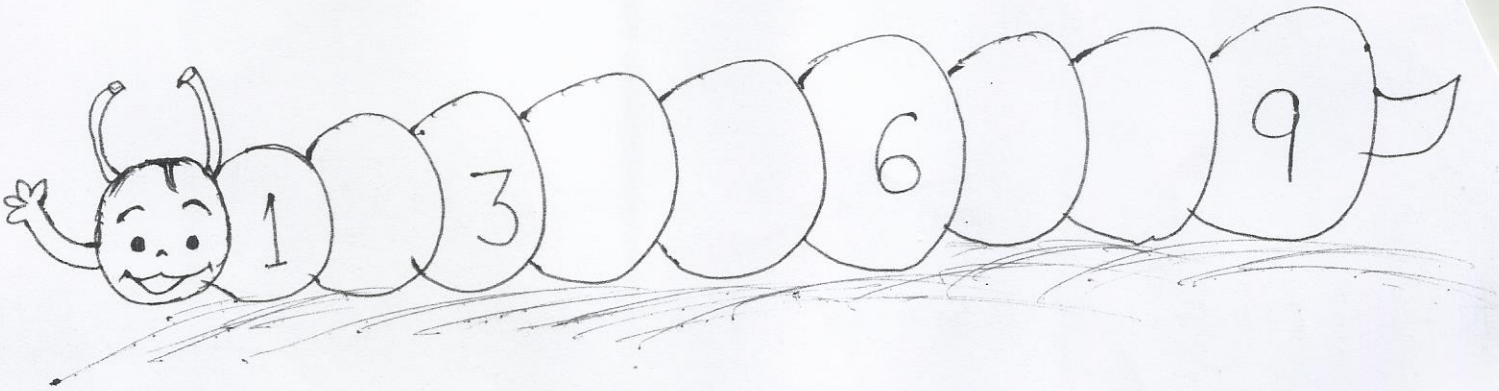

Write the Missing numbers -

Q.5

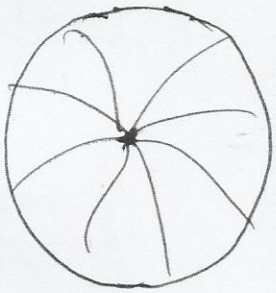

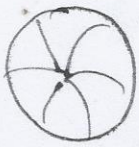

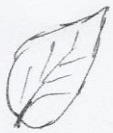

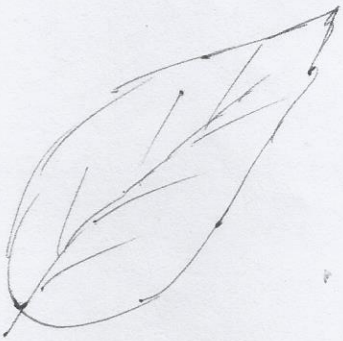

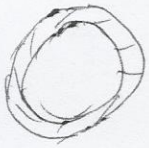

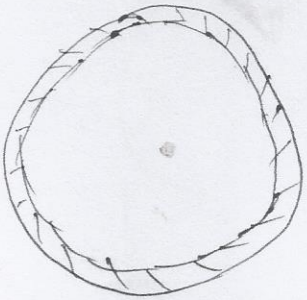

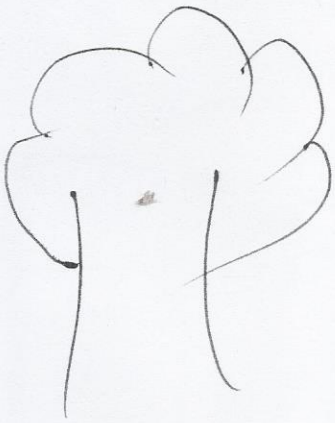

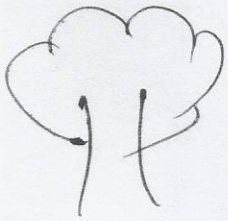

Tick(✓) the Bigger -

Q6

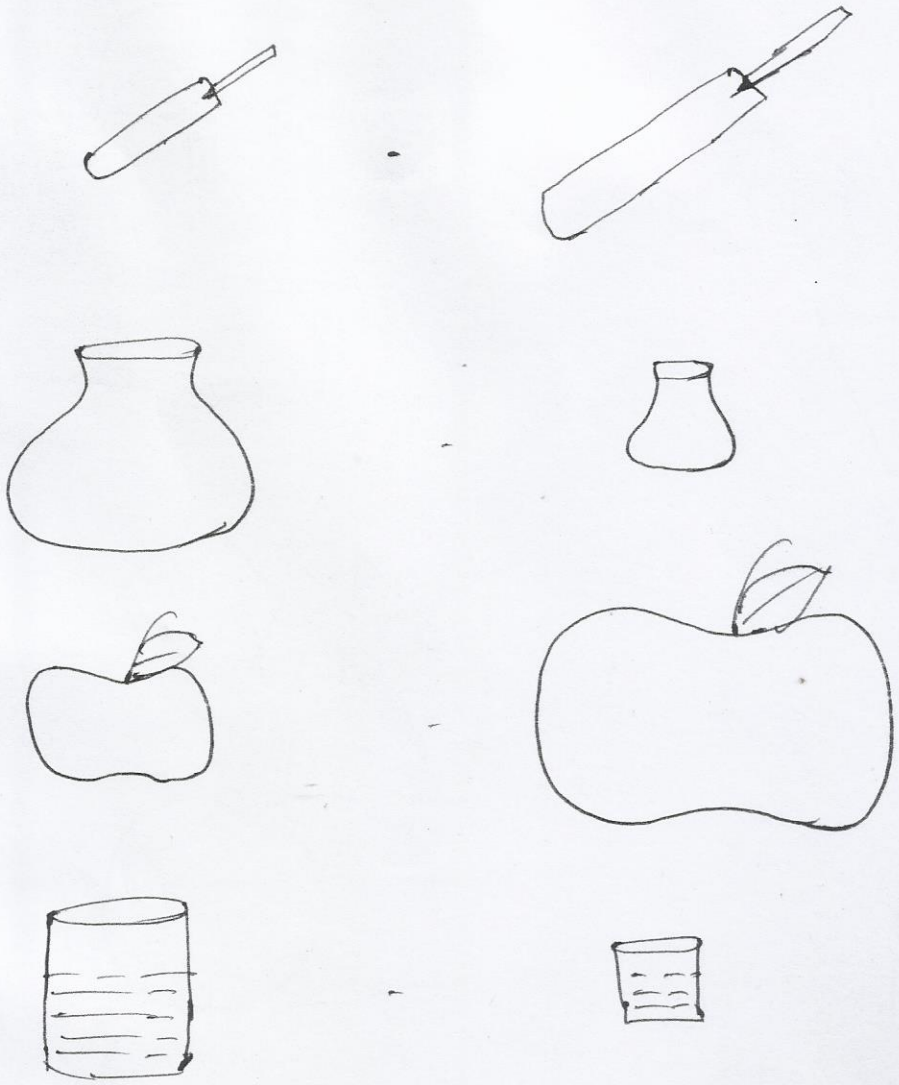

Tick (✓) the smaller

Q.7

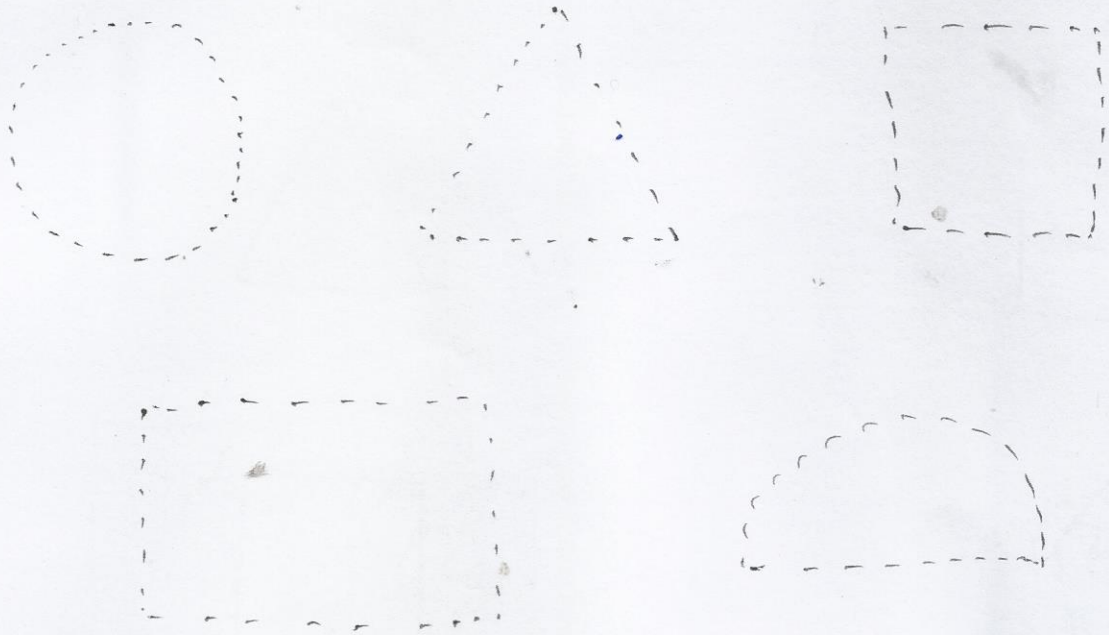

Trace the shapes.

Q.8 Match the same shapes.

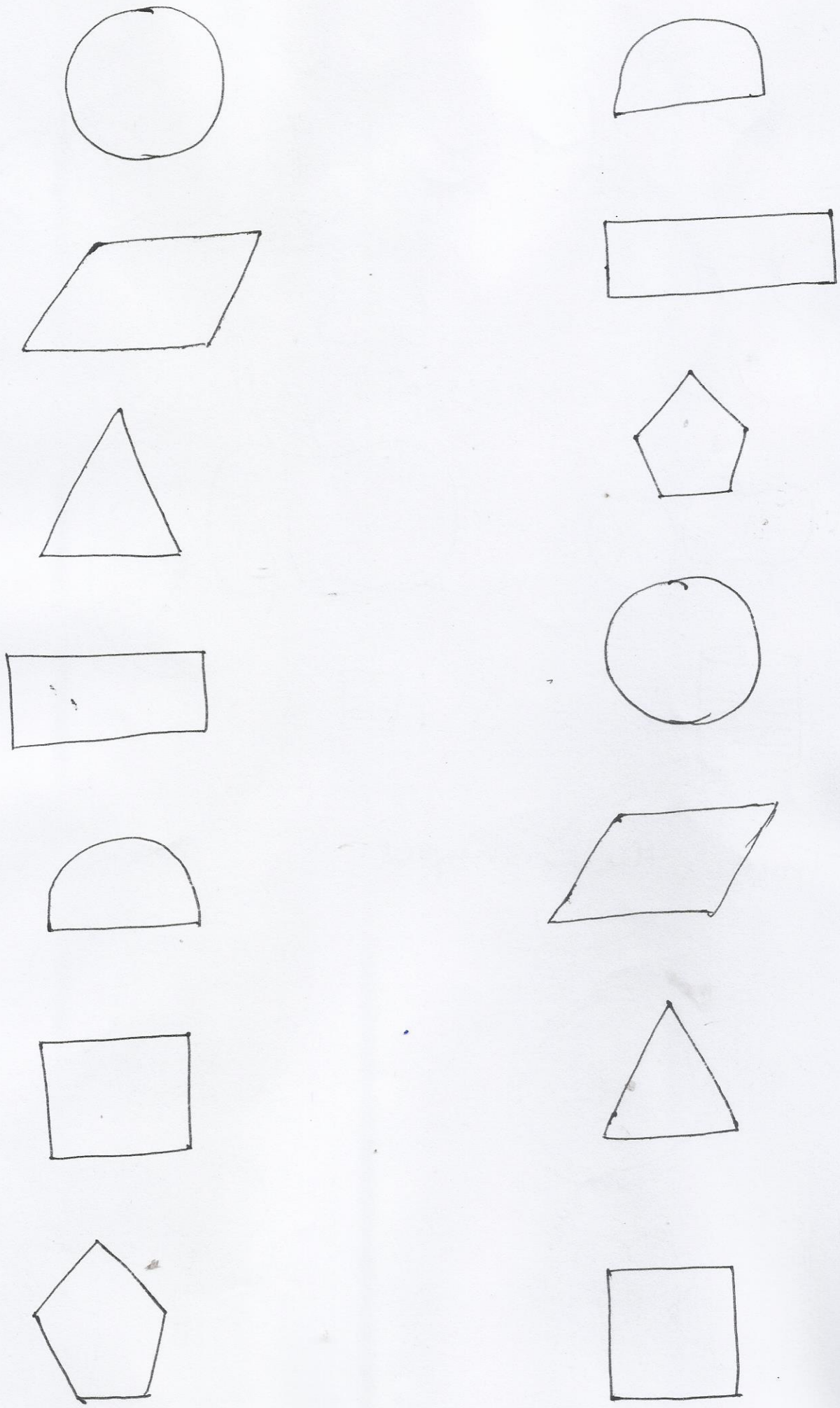

89 Count and Match -

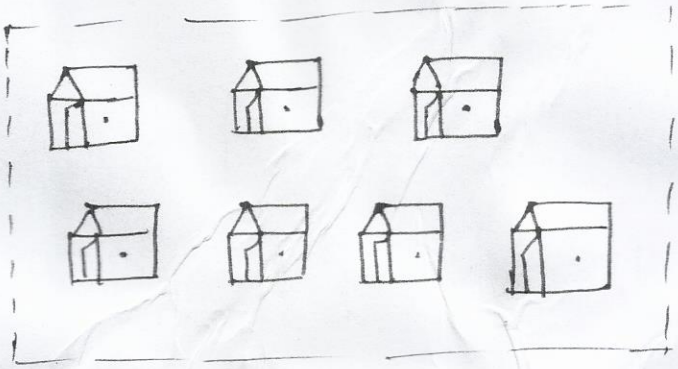

3

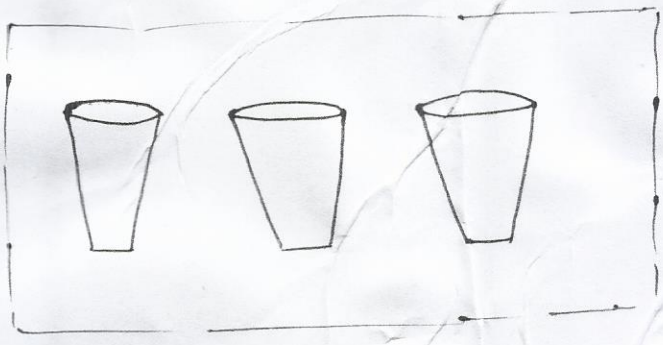

5

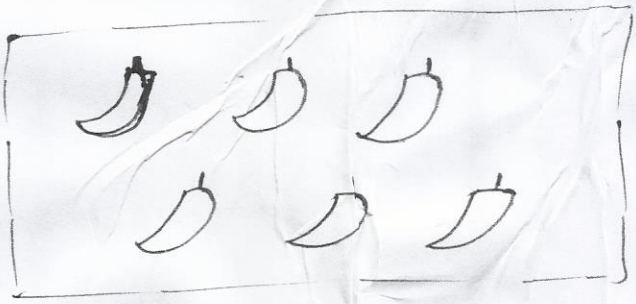

2

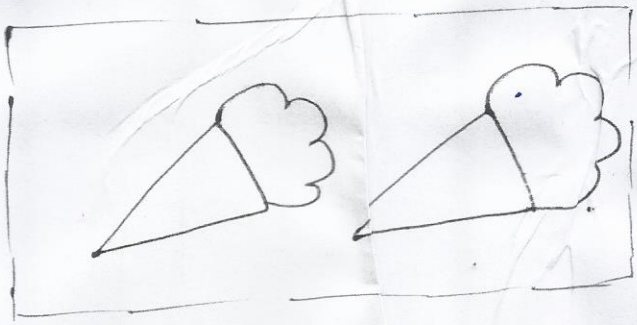

6

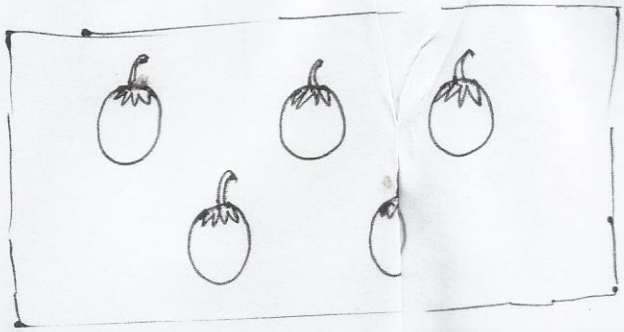

7

Q.10 What Comes After –

a). 1 ☐ ☐

b). 4 ☐ ☐

c) 7 ☐ ☐

d) 3 ☐ ☐

e) 2 ☐ ☐

f) 6 ☐ ☐

Q.11 What Comes before –

a) ☐ 6 , 7

(b) ☐ 4

c) ☐ 5

(d) ☐ 9

e) ☐ 3

f) ☐ 2

Q.12 What comes before and After –

a) 2 ☐ 4

(b) ☐ 6 ☐

c) ☐ 2 ☐

(d) ☐ 8 ☐

e) ☐ 3 ☐

(f) ☐ 5 ☐

g) ☐ 4 ☐

h) ☐ 9 ☐